Year 4

Multiplication and Division A

Name _____

1

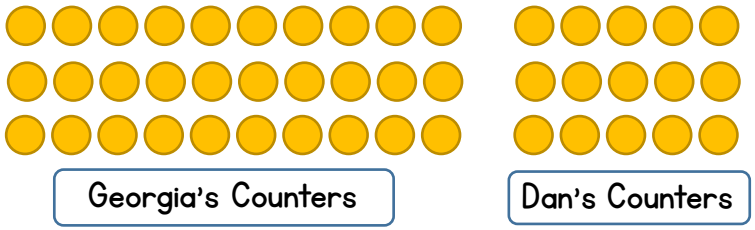

Georgia and Dan each have some counters.

Write down a multiplication to work out how many counters Georgia has.

or $10 \times 3 = 30$

$\boxed{3} \times \boxed{10} = \boxed{30}$

1 mark

Write down a multiplication to work out how many counters Dan has.

or $5 \times 3 = 15$

$\boxed{3} \times \boxed{5} = \boxed{15}$

1 mark

How many counters do they have altogether?

45 counters

1 mark

2

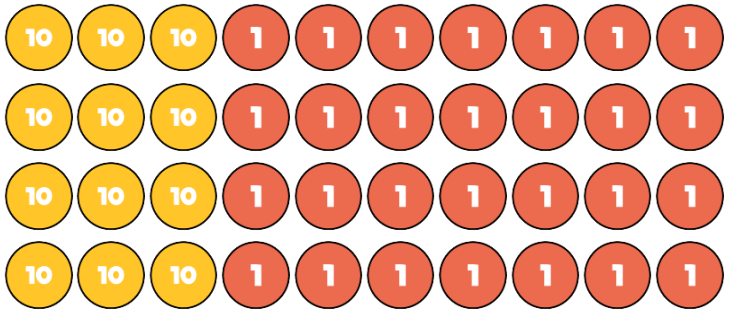

Amir is working out 37×4

He uses place value counters to help him.

Work out 37×4

Show all your working.

148

1 mark

3

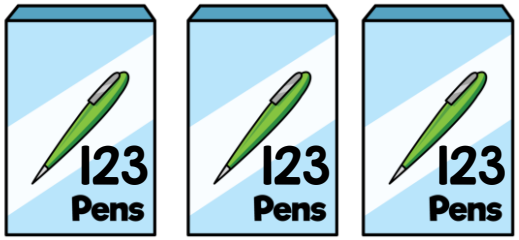

How many pens in total?

369 pens

1 mark

4 Work out the following multiplications.

$36 \times 8 =$ 288

$215 \times 7 =$ 1,505

2 marks

5 Tina has £2,000
She buys 6 new paintings.
Each painting costs £259
How much money does she have left?

1 mark for 6 paintings costing £1,554

£ 446

2 marks

6 Work out $5 \times 797 \times 2 =$ 7,970

Show or explain your method.

E.g. I did 5×2 first which is 10, the multiplied 797 by 10

2 marks

7 Complete the missing numbers.

	5	4	2
×			4
2	1	6	8
	1		

1 mark if 1 error has been made.

2 marks

8 A small bag of sweets contains 15 sweets.
A large bag of sweets contains 7 times as many as the small bag.
Max buys 8 bags of each.
How many sweets does he buy in total?

1 mark for working out that there are 105 sweets in a large bag.

960 sweets

2 marks

Circle how confident you feel with multiplication.

1	2	3	4	5
Not confident				Very confident